Digi-Trailblazers

Spring 2019

Examination Paper

Part A (Theoretical)

Candidate name: _____

Centre name: _____

Candidate instructions

- Write your name and the name of your centre above.
- The total examination time is 90 minutes:
  - **45 minutes for Part A (Theoretical)**
  - 45 minutes for Part B (Practical)
- Your teacher will tell you if you are completing the Theoretical and Practical questions at this time (Part A and B), just the Theoretical questions (Part A) or just the Practical questions (Part B).
- Complete all of the questions you are given.
- Write all of your answers to Part A in this booklet. Write these answers in pen.

Ask your teacher if you are not sure what to do.

For teacher's use only

NCC Education Student ID:	

Part A: Understanding Computing (50 marks)

Tick ONE (1) correct answer for each question

Question 1

Which ONE (1) of the following is used to lock accounts and demand payment for release?

- ☐ Virus
- ☐ Trojan
- ☐ Ransomware
- ☐ Phishing

4 marks

Question 2

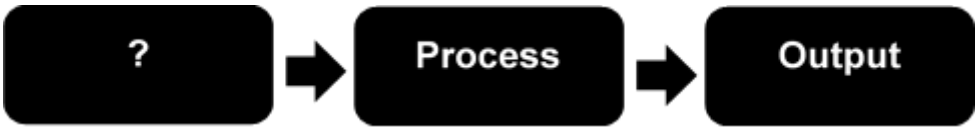

Which ONE (1) of the following is missing from the diagram below?

- ☐ Display
- ☐ Input
- ☐ Print
- ☐ Online

4 marks

© NCC Education Limited 2019

Source: Images from pixabay.com © 2019

Question 3

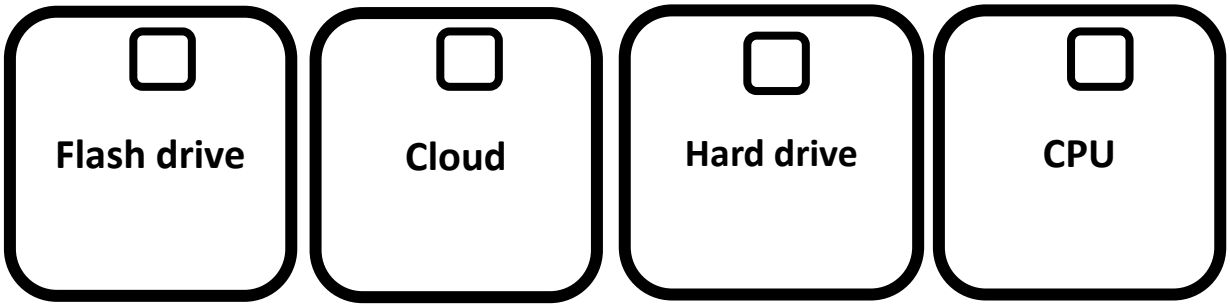

Which ONE (1) of the following is not a form of storage?

4 marks

Question 4

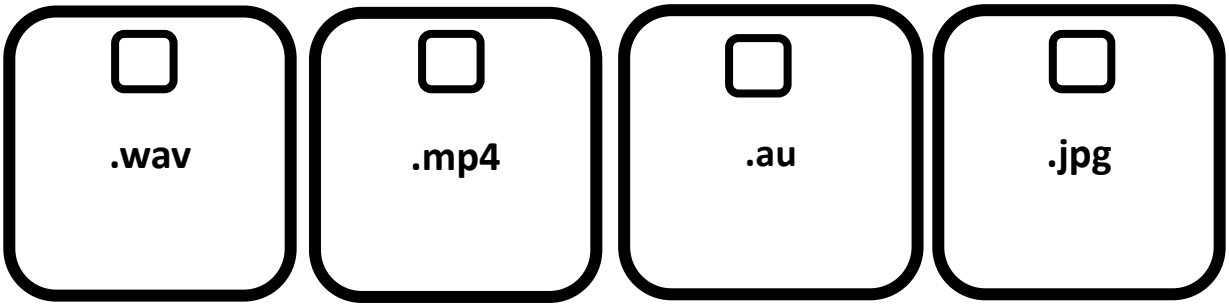

Which ONE (1) of the following is a video file?

4 marks

© NCC Education Limited 2019

Source: Images from pixabay.com © 2019

Question 5

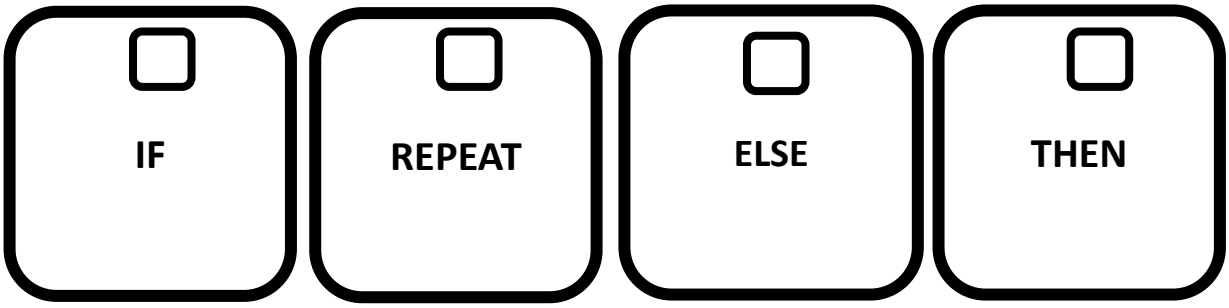

Which ONE (1) of the following is a type of Loop used in programming?

4 marks

Question 6

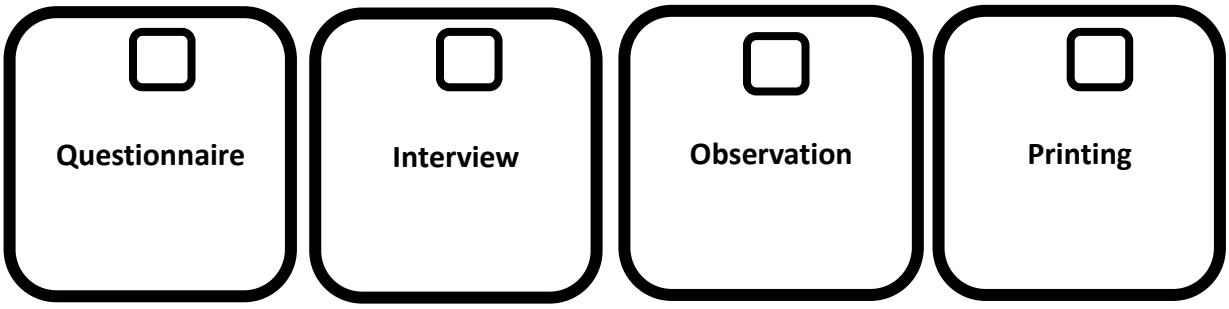

Which ONE (1) of the following is **not** used as a way to collect data?

4 marks

© NCC Education Limited 2019

Source: Images from pixabay.com © 2019

Question 7

Which ONE (1) of the following programming commands is an operator?

- ☐ Subtract (-)
- ☐ For
- ☐ Print
- ☐ Variable

4 marks

Question 8

If you were a small business owner which ONE (1) of the following applications would you use to store financial data?

- ☐ Word processor
- ☐ Presentation software
- ☐ Image editor
- ☐ Spreadsheet

4 marks

Question 9

Which ONE (1) of the following uses a computer system to operate?

- ☐ Mobile phone
- ☐ Car
- ☐ Washing machine
- ☐ All use a computer system

4 marks

© NCC Education Limited 2019

Source: Images from pixabay.com © 2019

Question 10

Manufacturing uses which ONE (1) of the following computer models?

- ☐ Financial forecasting
- ☐ Robotics
- ☐ X-ray
- ☐ Traffic light

4 marks

Question 11

Which ONE (1) of the following is not a type of network?

- ☐ Star
- ☐ Bus
- ☐ Ring
- ☐ Bar

4 marks

© NCC Education Limited 2019

Source: Images from pixabay.com © 2019

Question 12

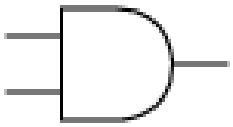

Which ONE (1) of the following Boolean operators is shown in the image below?

- ☐ AND
- ☐ NOT
- ☐ OR
- ☐ NOR

4 marks

Question 13

The ASCII number for the uppercase letter N is 78. Which ONE (1) represents the binary equivalent number?

- ☐ 0100 1110
- ☐ 0100 1100

2 marks

© NCC Education Limited 2019

Source: Images from pixabay.com © 2019

Digi-Trailblazers

Spring 2019

Examination Paper

Part B (Practical)

Candidate name: _____

Centre name: _____

Candidate instructions

- Write your name and the name of your centre above.
- The total examination time is 90 minutes:
  - 45 minutes for Part A (Theoretical)
  - **45 minutes for Part B (Practical)**
- Your teacher will tell you if you are completing the Theoretical and Practical questions at this time (Part A and B), just the Theoretical questions (Part A) or just the Practical questions (Part B).
- Complete all of the questions you are given.
- Part B will be completed using a computer.
- Any computer-based work must be saved following your teacher's instructions.

Ask your teacher if you are not sure what to do.

For teacher's use only

NCC Education Student ID:	

© NCC Education Limited 2019

Source: Images from pixabay.com © 2019

Part B: Using Computers (50 marks)

Question 14

a) Imagine you are a party organiser for an entertainment company. The owner would like to see how many guests have attended each party over the first 6 months of this year. Use spreadsheet software to produce spreadsheet using the data below.

Guests attending:
January: 502
February: 232
March: 843
April: 338
May: 646
June: 989

Choose a layout, font and colour scheme for your spreadsheet that you think the owner would like. Your spreadsheet must include a suitable title and formatting.

10 marks

b) Add ONE (1) suitable chart to the spreadsheet including a title, vertical and horizontal axis labels.

8 marks

c) Add a formula to calculate the total number of guests attending over the first six months.

2 marks

d) How can you test the accuracy of the spreadsheet?

2 marks

© NCC Education Limited 2019

Source: Images from pixabay.com © 2019

Question 15

a) Design a questionnaire that allows you to find out the following information:

- Mrs
- My first name is Alexandra
- My surname is Donald
- My date of birth is 12 July 1995
- I am 23 years old

Plan your design in the box below:

5 marks

b) Other than the example data included in part a) above, state FIVE (5) **OTHER** pieces of data could be included in a questionnaire to find out more about the individual?

1. _____
2. _____
3. _____
4. _____
5. _____

5 marks

© NCC Education Limited 2019

Source: Images from pixabay.com © 2019

Question 16

a) In programming not calling a function is a common error in programming. List TWO (2) types of errors that you might find in a program.

1. _____

2. _____

4 marks

b) Debugging during testing is key to the delivery of operational programs. State TWO (2) ways you can test your program is working correctly.

1. _____

2. _____

4 marks

Question 17

In a word processor, write an algorithm that shows the steps that you would take to apply for a job online.

10 marks

End of paper

© NCC Education Limited 2019

Source: Images from pixabay.com © 2019